Math Kangaroo 2015 Sample Questions

LEVELS 1 AND 2

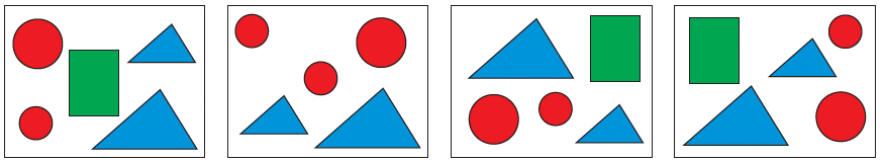

SAMPLE QUESTION FOR 3 POINTS

Look closely at these four pictures.

Which figure is missing from one of the pictures?

A) 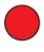 B) 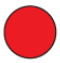 C) 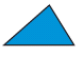 D) 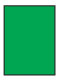 E) 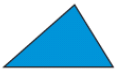

SAMPLE QUESTION FOR 4 POINTS

Marko has 9 pieces of candy and Tomo has 17 pieces of candy. How many pieces of candy does Tomo need to give to Marko so that each boy has the same number of pieces of candy?

A) 2 B) 3 C) 4 D) 5 E) 6

SAMPLE QUESTION FOR 5 POINTS

A ship was attacked by pirates. One by one the pirates climbed a rope to get to the ship. The pirate captain was the eighth pirate to climb, and there were as many pirates in front of him as behind him. How many pirates climbed the rope?

A) 7 B) 8 C) 12 D) 15 E) 16

Copyright since 2003 Math Kangaroo in USA, NFP Inc. All rights reserved

Math Kangaroo 2015 Sample Questions

LEVELS 3 AND 4

SAMPLE QUESTION FOR 3 POINTS

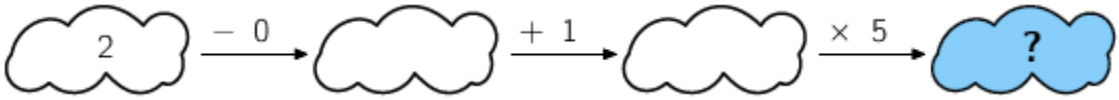

A) 6 B) 7 C) 8 D) 10 E) 15

SAMPLE QUESTION FOR 4 POINTS

My umbrella has KANGAROO written on top. It is shown in the picture on the right. Which of the pictures below also shows my umbrella?

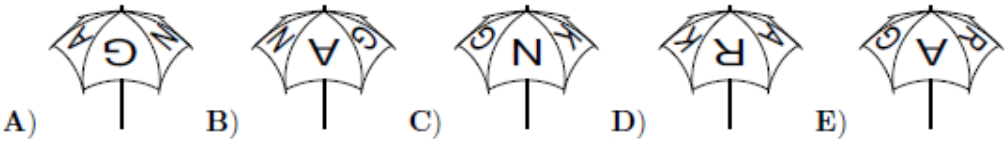

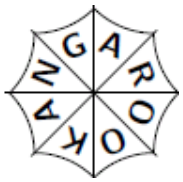

SAMPLE QUESTION FOR 5 POINTS

We can fill a certain barrel with water if we use water from 6 small pitchers, 3 medium pitchers and one large pitcher, or from 2 small pitchers, 1 medium pitcher and 3 large pitchers. If we use only large pitchers of water, how many of them do we need to fill the barrel?

A) 4 B) 5 C) 6 D) 7 E) 8

Copyright since 2003 Math Kangaroo in USA, NFP Inc. All rights reserved

Math Kangaroo 2015 Sample Questions

LEVELS 5 AND 6

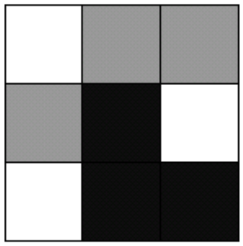

SAMPLE QUESTION FOR 3 POINTS

Sam painted the 9 squares as shown in the figure below using the colors black, white, and gray. At least how many squares does he need to repaint so that no two squares with a common side are the same color?

A) 2 B) 3 C) 4 D) 5 E) 6

SAMPLE QUESTION FOR 4 POINTS

A student wrote down a natural number. When she divided the number by 9, the remainder was 7. What is the remainder when twice that number is divided by 9?

A) 1 B) 2 C) 5 D) 6 E) 7

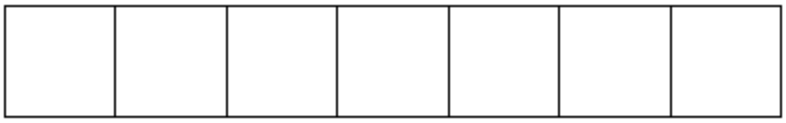

SAMPLE QUESTION FOR 5 POINTS

In how many ways can you color 3 different cells in the strip shown below so that no 2 neighboring cells are colored?

A) 6 B) 7 C) 8 D) 9 E) 10

Copyright since 2003 Math Kangaroo in USA, NFP Inc. All rights reserved

Math Kangaroo 2015 Sample Questions

LEVELS 7 AND 8

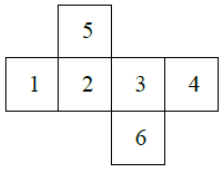

SAMPLE QUESTION FOR 3 POINTS

The net of a cube with numbered faces is shown in the diagram. Sasha correctly adds the numbers on opposite faces of this cube. What three totals does Sasha get?

A) 4, 6, 11 B) 4, 5, 12 C) 5, 6, 10 D) 5, 7, 9 E) 5, 8, 8

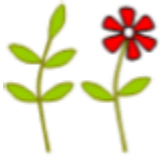

SAMPLE QUESTION FOR 4 POINTS

A bush has 10 branches. Each branch has either 5 leaves only or 2 leaves and 1 flower. Which of the following could be the total number of leaves the bush has?

A) 45 B) 39 C) 37 D) 31 E) None of A) to D).

SAMPLE QUESTION FOR 5 POINTS

In a group of kangaroos, the two lightest kangaroos weigh 25% of the total weight of the group. The three heaviest kangaroos weigh 60% of the total weight. How many kangaroos are in the group?

A) 6 B) 7 C) 8 D) 15 E) 20

Copyright since 2003 Math Kangaroo in USA, NFP Inc. All rights reserved